Panda Sums

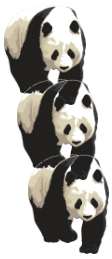 + ☐ = 10

三 + 七 = 十

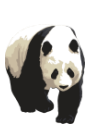 + ☐ = 10

一 + 九 = 十

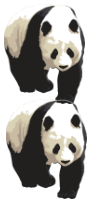 + ☐ = 10

二 + 八 = 十

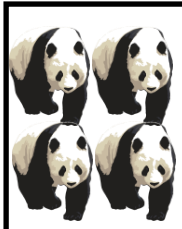 + ☐ = 10

四 + 六 = 十

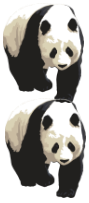 + ☐ = 7

二 + 五 = 七

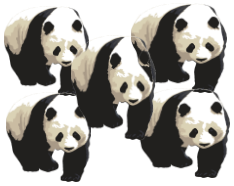 + ☐ = 10

五 + 五 = 十

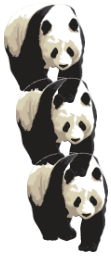 + ☐ = 9

三 + 六 = 九

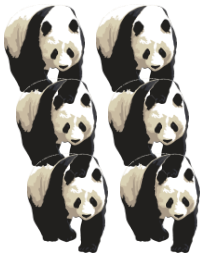 + ☐ = 8

六 + 二 = 八

© RZSS

Panda Sums

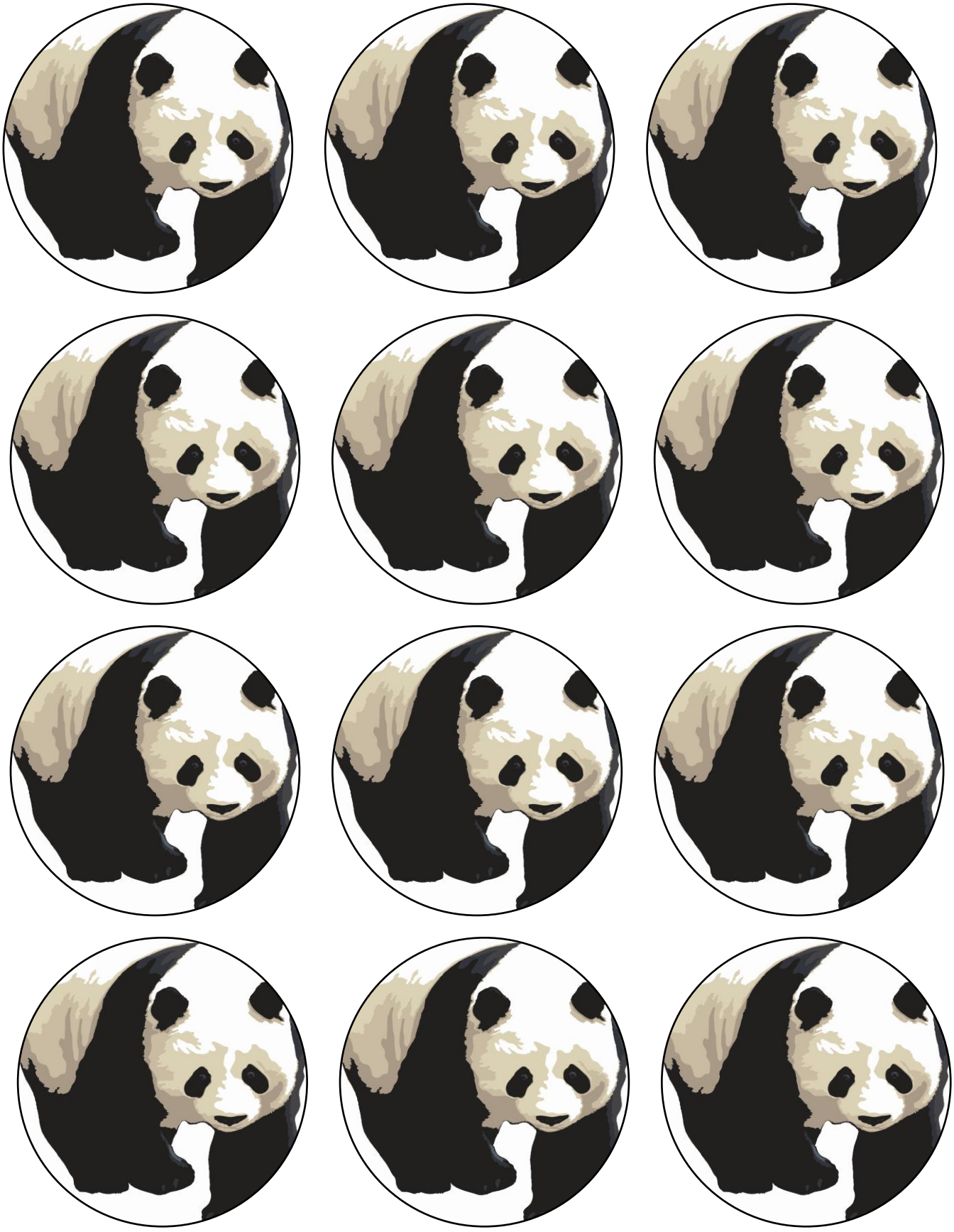

You may wish to print and laminate these pandas to use as ‘counting counters’ to help the pupils with the panda sums.